Task 1 23.06.2021 Comparing numbers 2

1. Circle the smaller number in each pair

a)

Tens	Ones
4	6

Tens	Ones
5	1

b)

Tens	Ones
7	2

Tens	Ones
7	1

2. Circle the **greater** number in each pair.

a) 37 81

b) 90 9

c) 16 72

3 Write <, > or = to compare the numbers.

a) 19 ◯ 41

b) 51 ◯ 24

c) 79 ◯ 80

d) 100 ◯ 93

4 Use the digit cards.

0 1 2 3 4 5 6

Make a number greater than 25 _____

Make a number less than 72 _____

Make a number greater than 59 _____

Task 2 23.06.2021 Comparing numbers 2

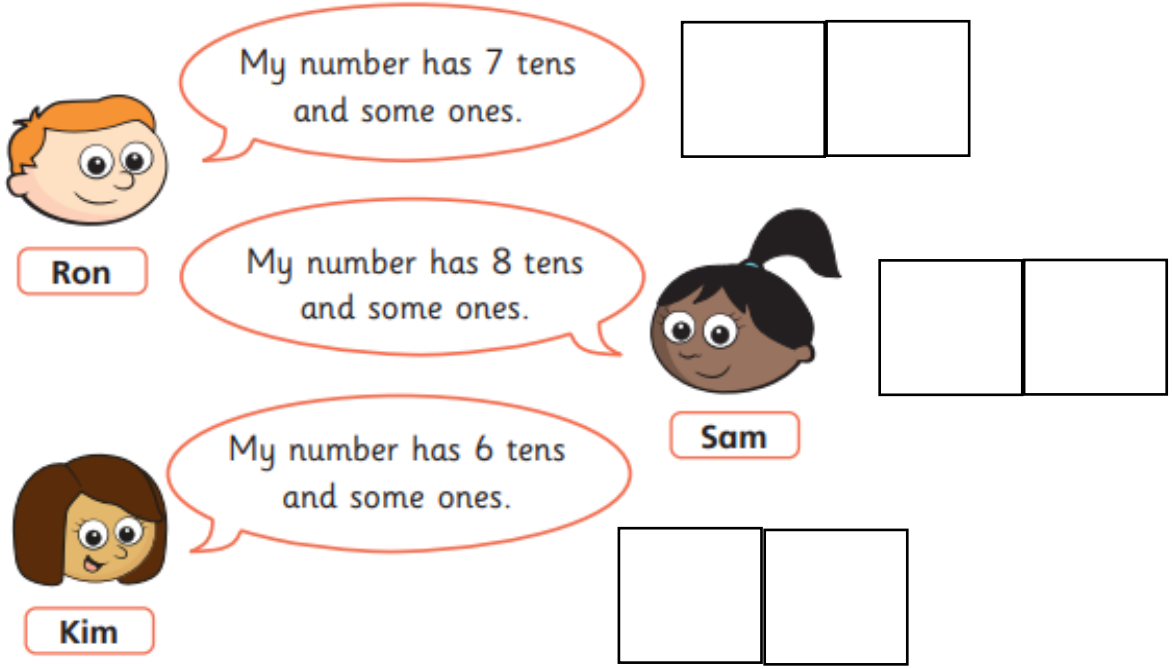

1. Who has the smallest number?

_____

2. Who has the greatest number?

_____